How Much Is it?

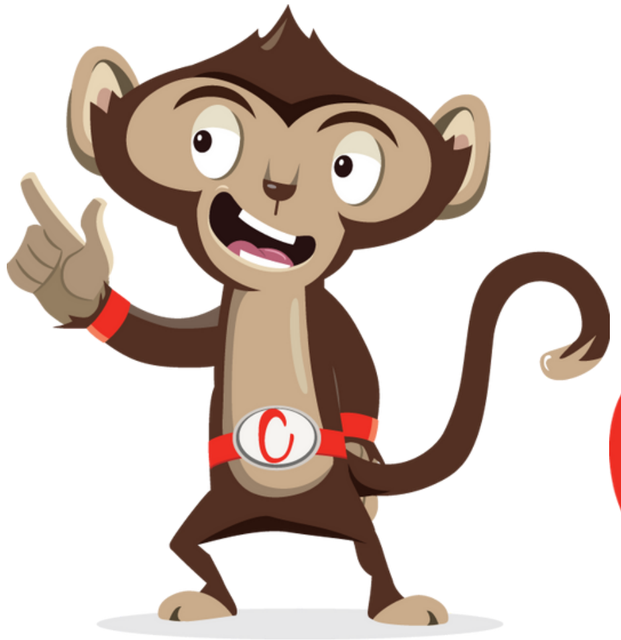

Chest Heart & Stroke

Foundation

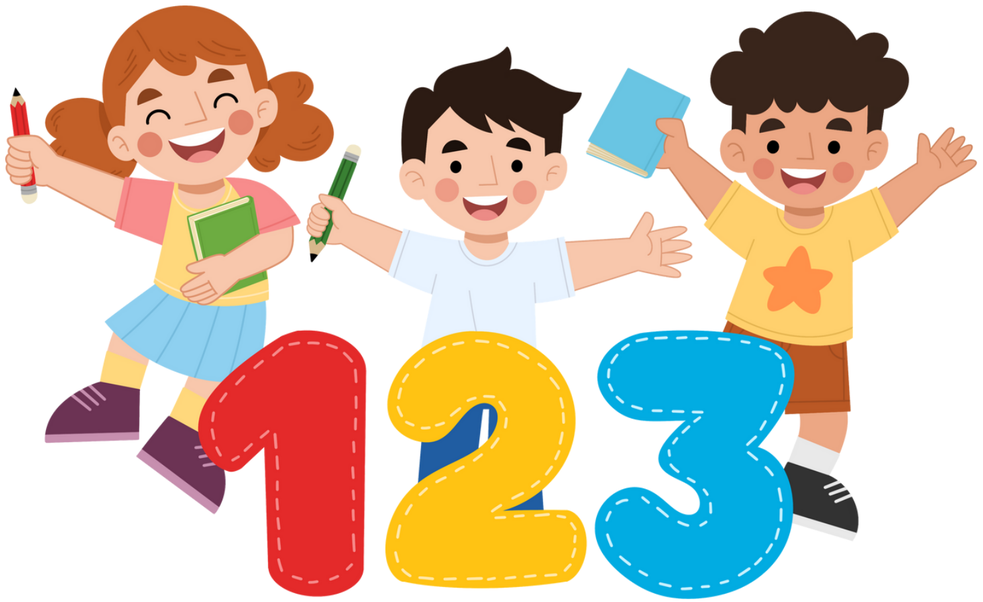

Time: 5 minutes

Resources : Shop Keeping Items

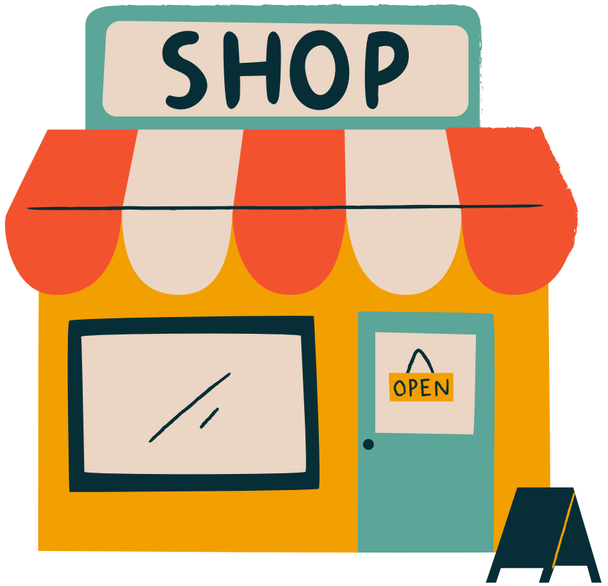

Instructions

Divide pupils into groups giving them different items to sell to their tables as shop keepers. Using pretend 1ps or counters to encourage pupils to count up to 10p. The teacher can put stickers on items to let pupils know how much they cost eg. apples = 2p, bread = 5p etc. Then change over the shop keeper so all the pupils can have a go.

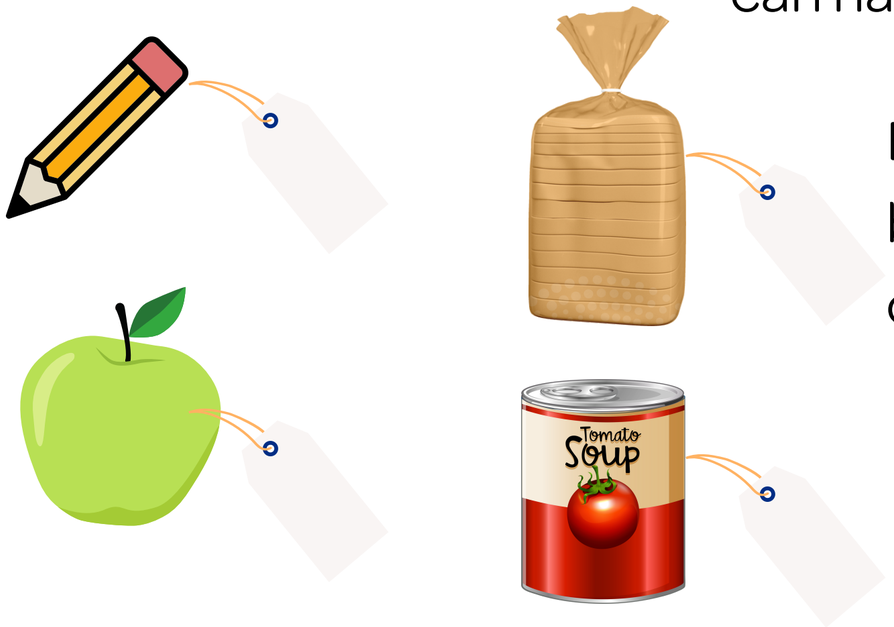

Encourage play and creativity with this exercise. Perhaps to begin with show an example of how you would use your coins to count to eg. 3p for the pencil.

KS1

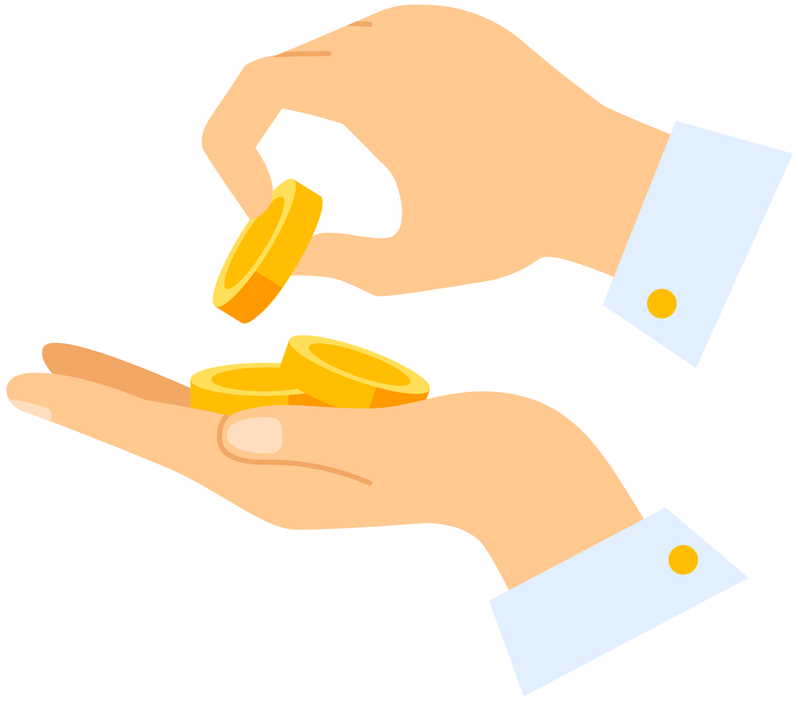

Time: 5 minutes

How much is it?

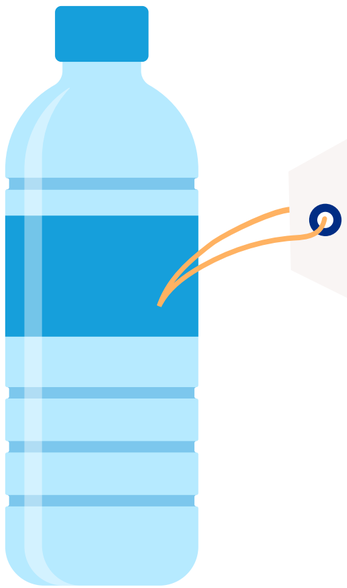

30p

1. 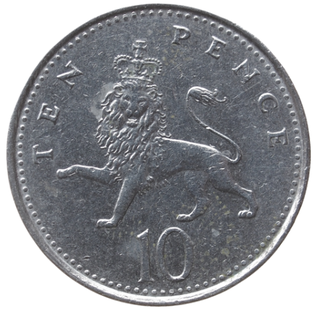 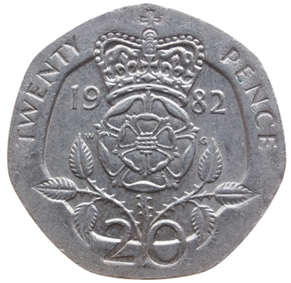

Stand with hands on your head

2. 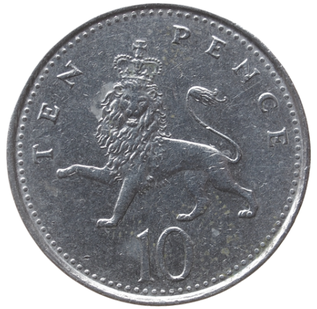 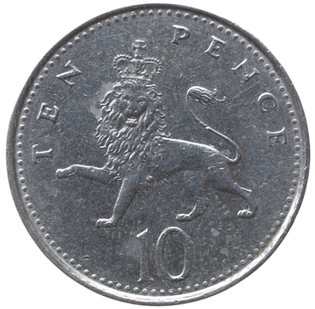

Stand with arms folded

3. 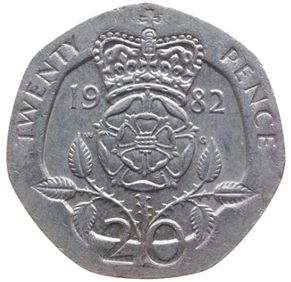 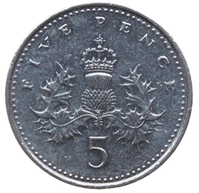

Stand with hands on shoulders

Correct Answer is:

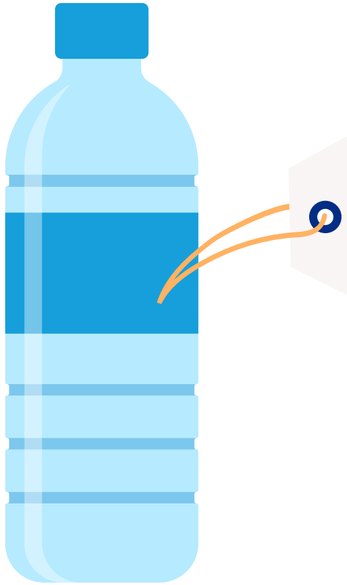

30p 1.

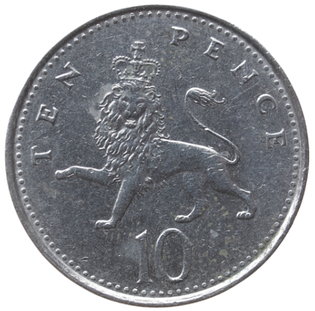

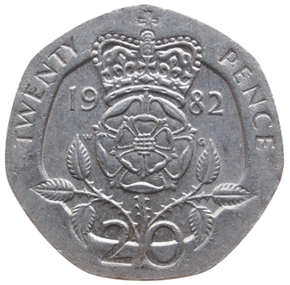

Stand with hands on your head

How much is it?

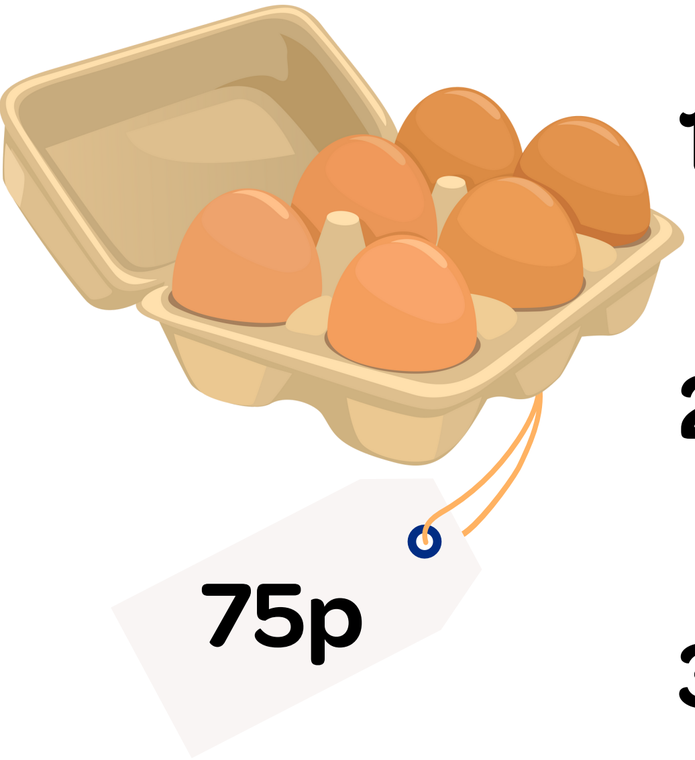

1. 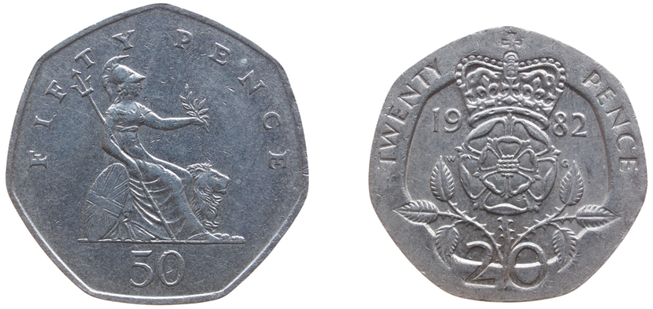

Stand with hands on your head

2. 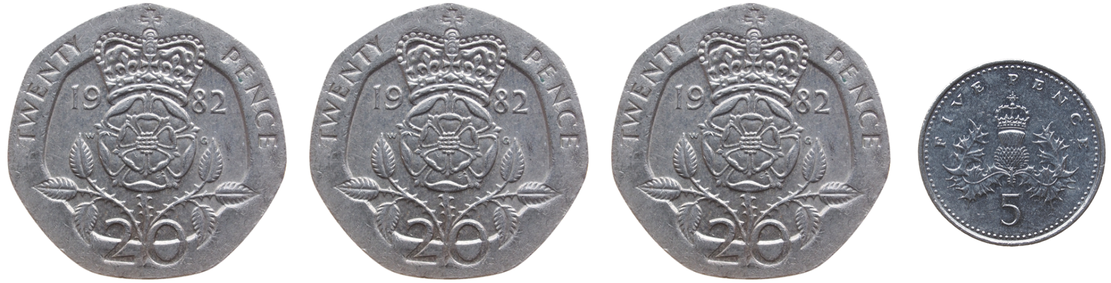

Stand with arms folded

3. 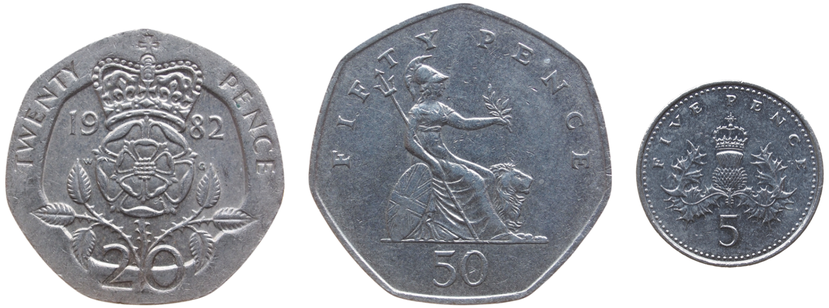

Stand with hands on shoulders

Correct Answer is:

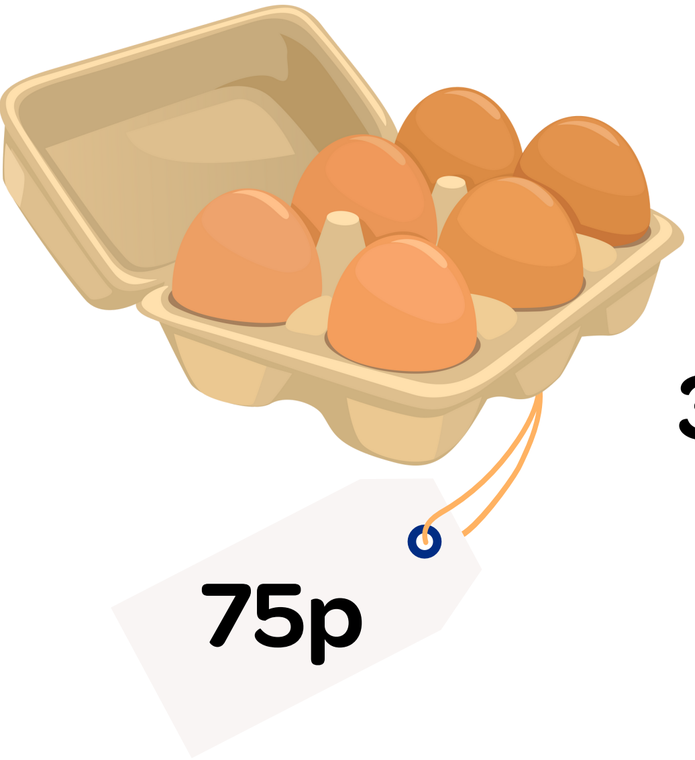

3.

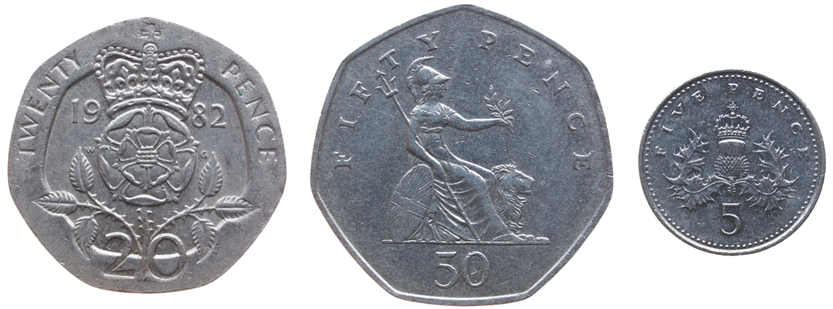

Stand with hands on shoulders

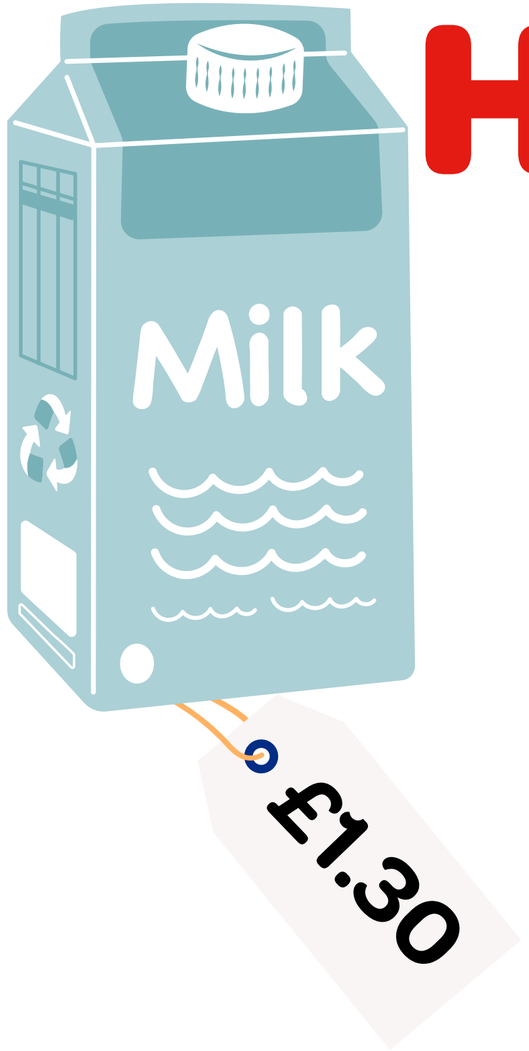

How much is it?

1. 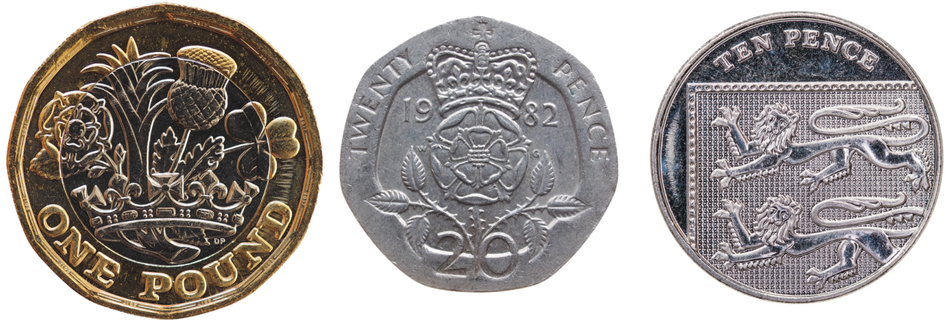

Stand with hands on your head

2. 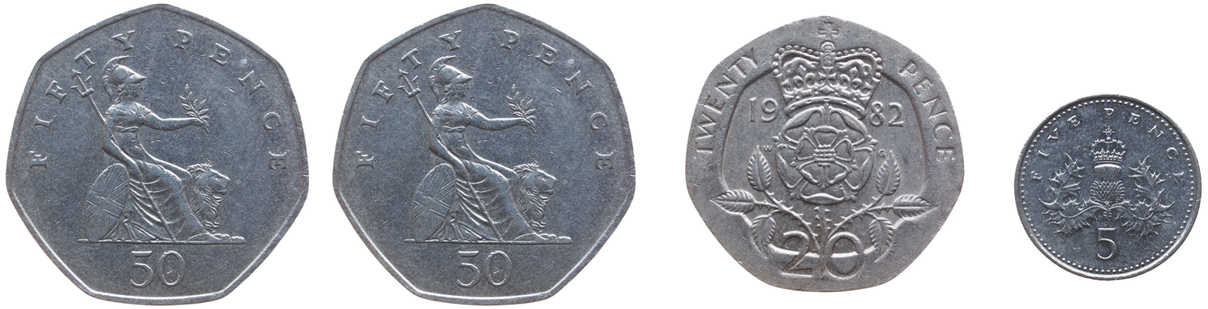

Stand with arms folded

3. 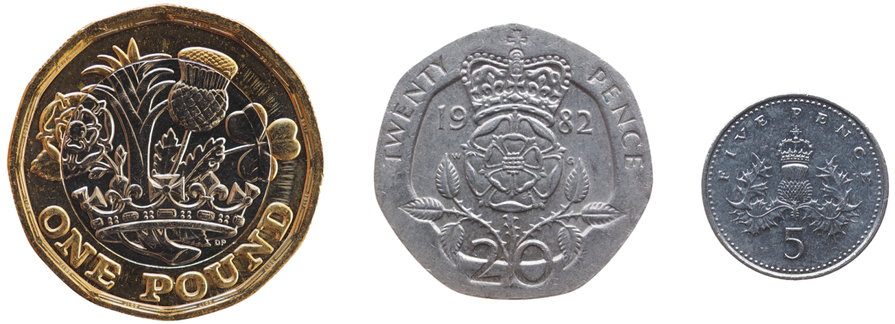

Stand with hands on shoulders

Chest Heart & Stroke

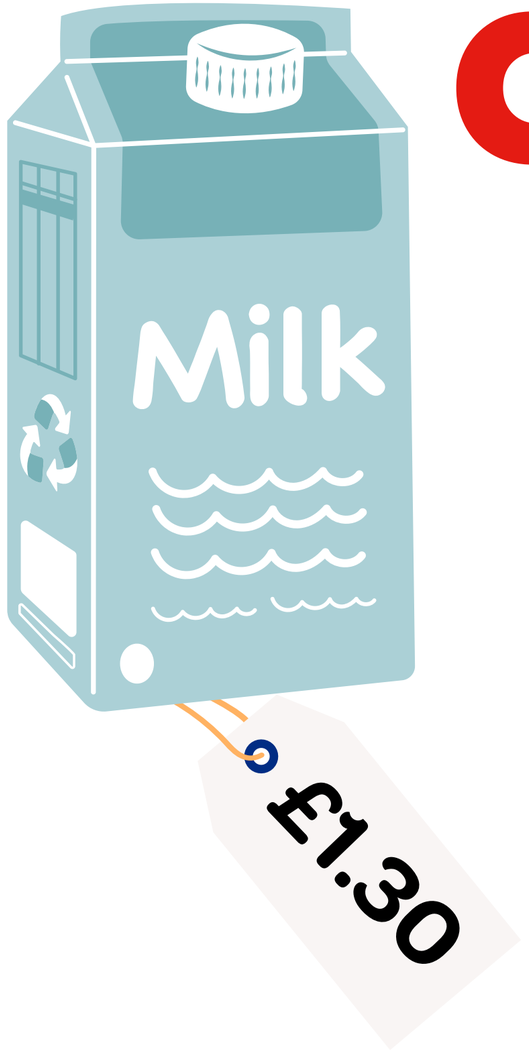

Correct Answer is:

1.

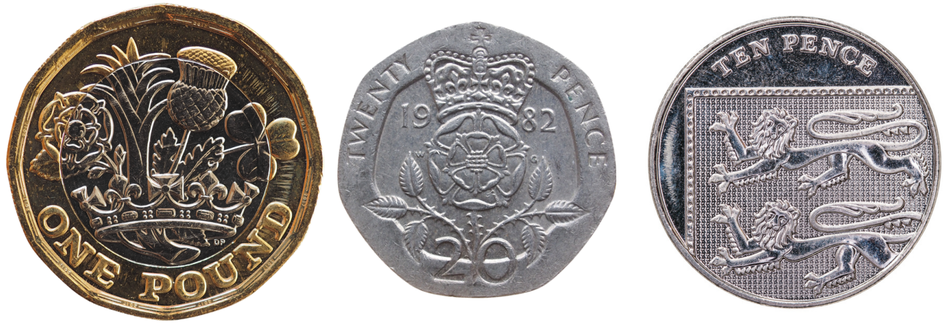

Stand with hands on your head

How much is it?

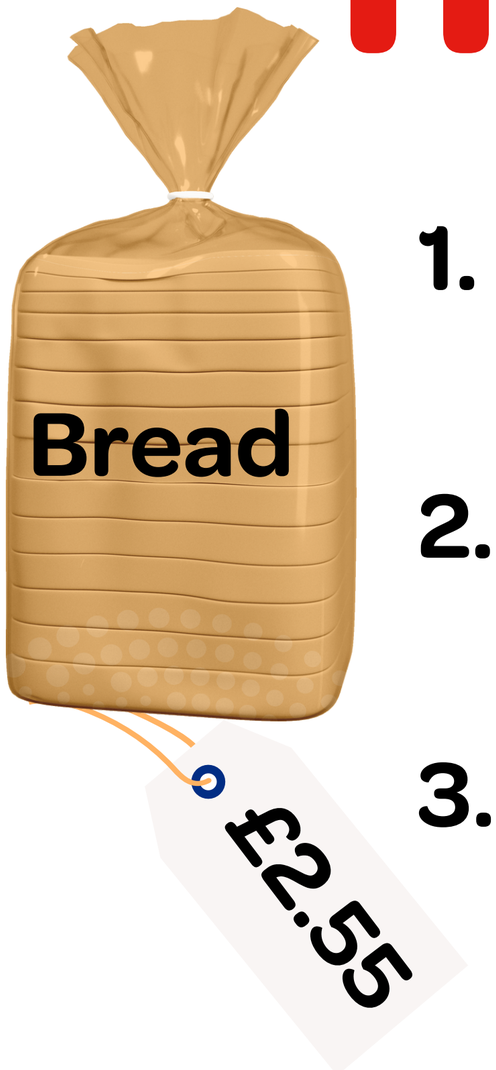

1.

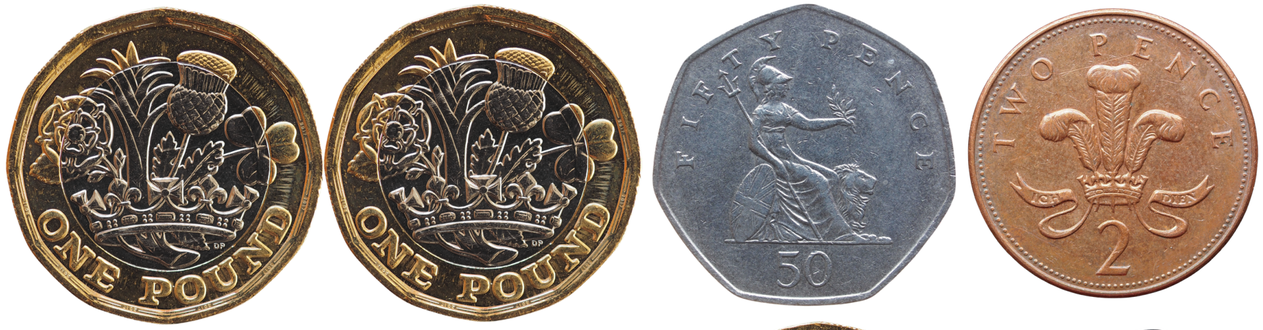

Stand with hands on your head

2.

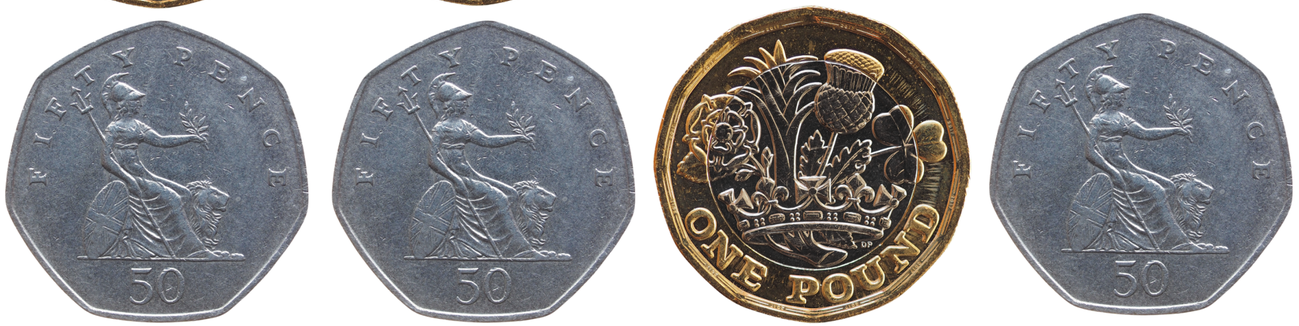

Stand with arms folded

3.

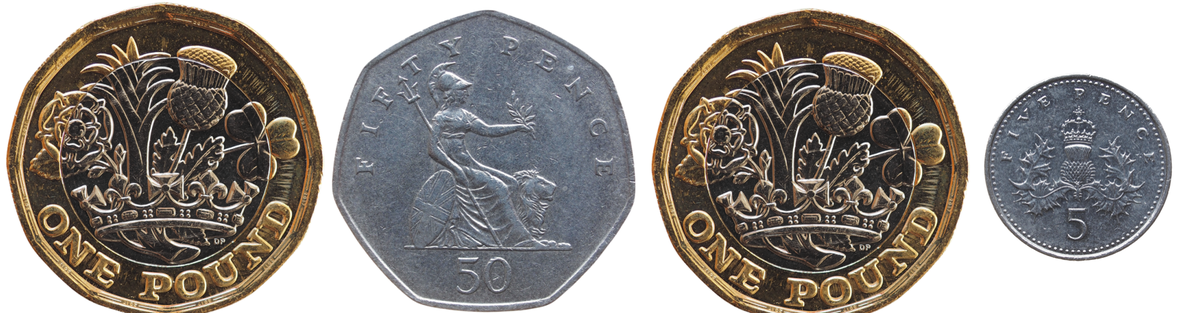

Stand with hands on shoulders

Correct Answer is:

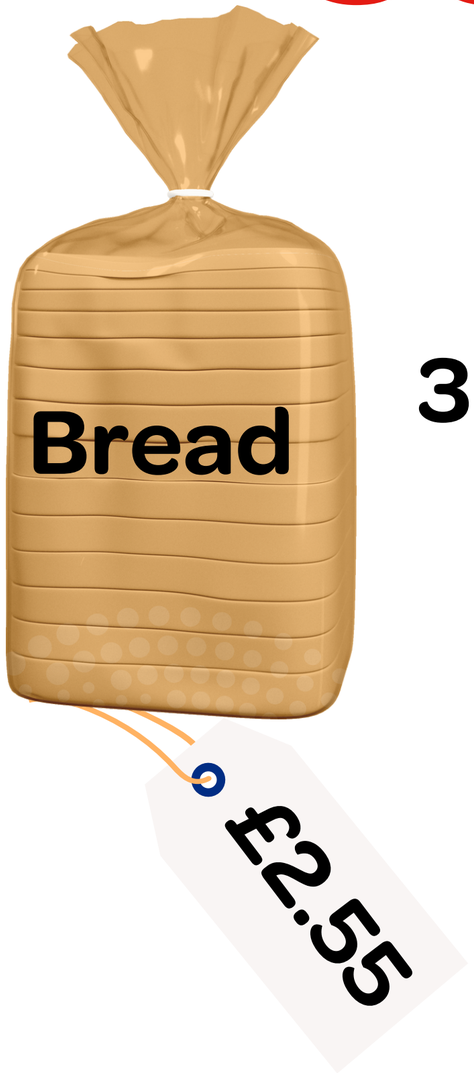

3.

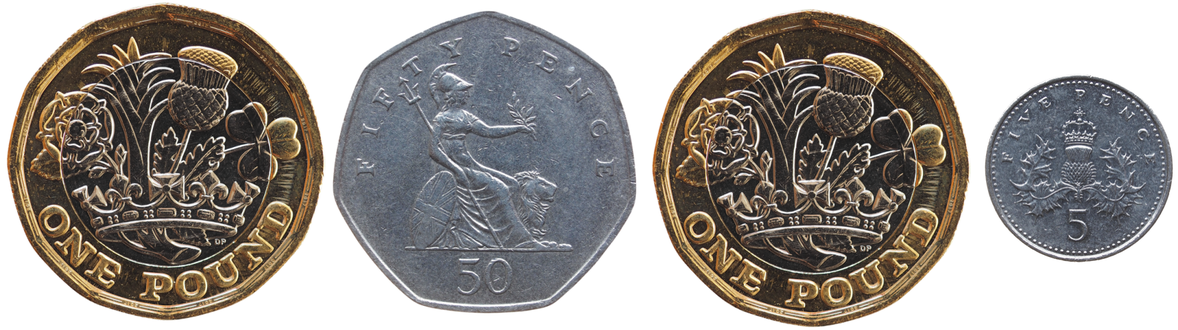

Stand with hands on shoulders

KS2

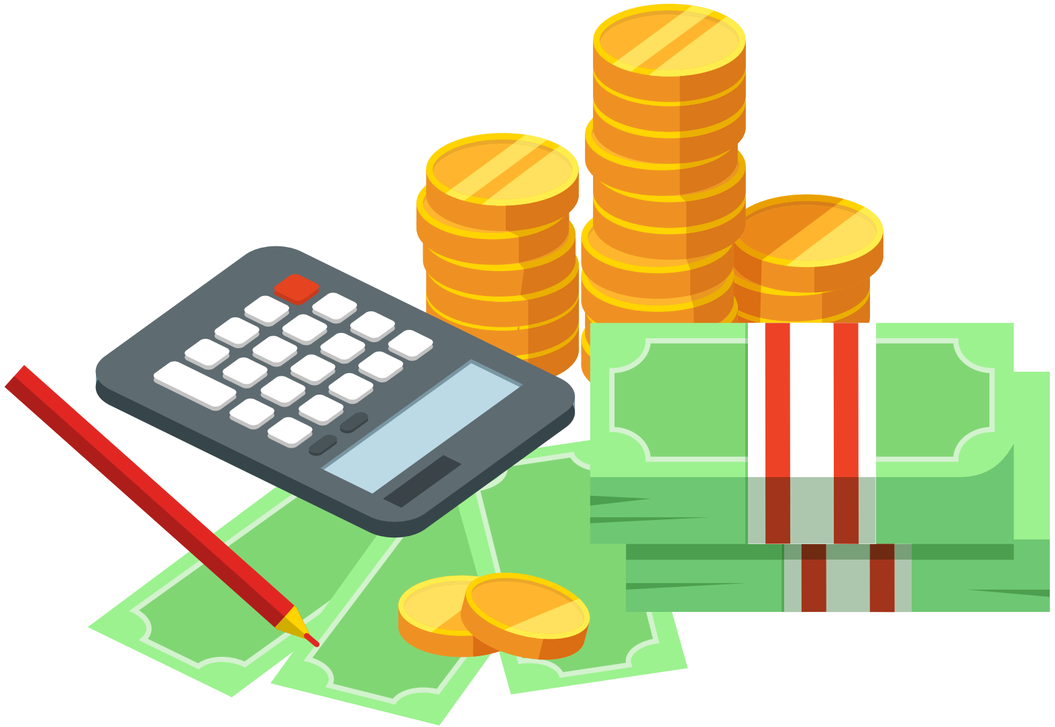

Time: 5 minutes

How much is it?

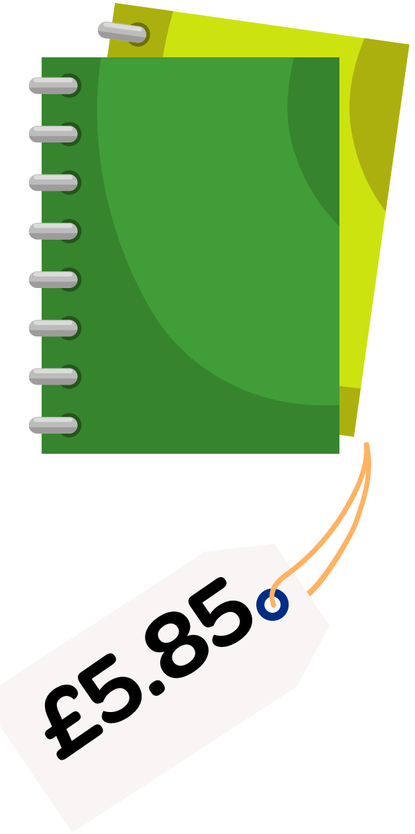

1. 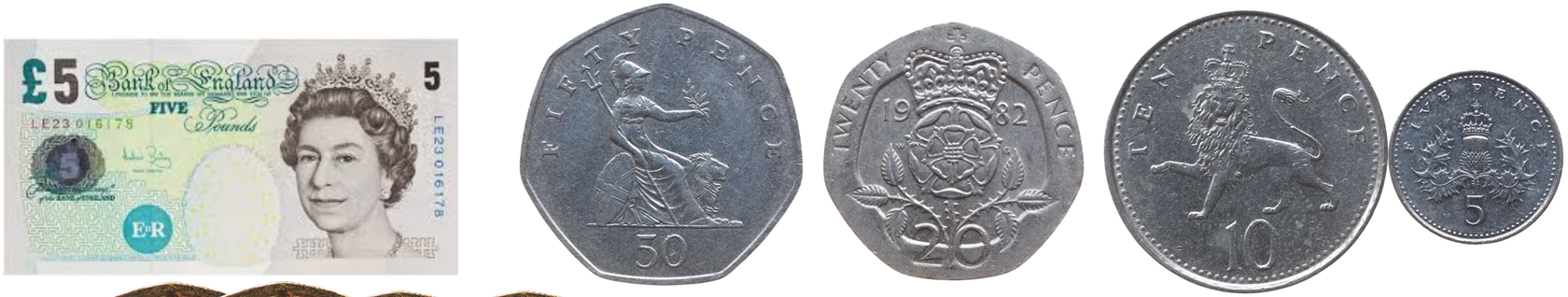

Balance on one leg

2. 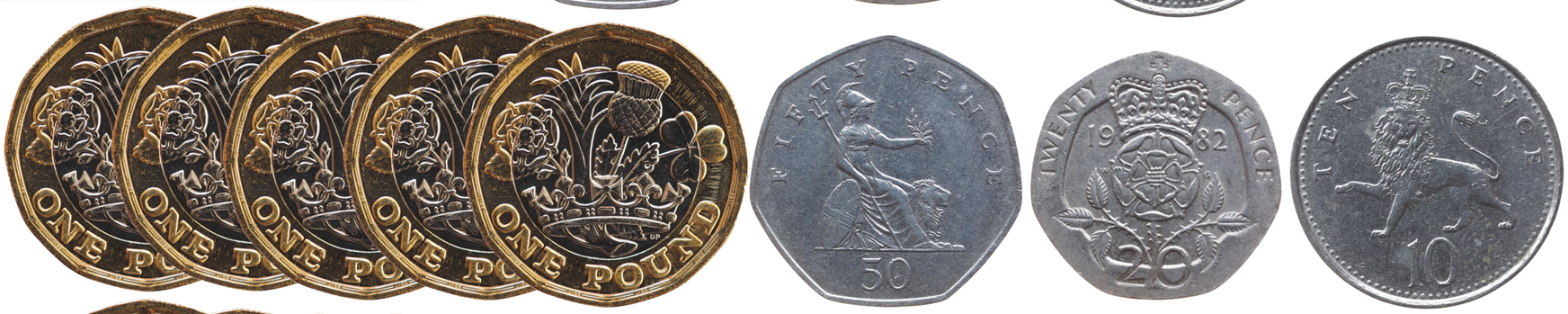

Stand with hands on head

3. 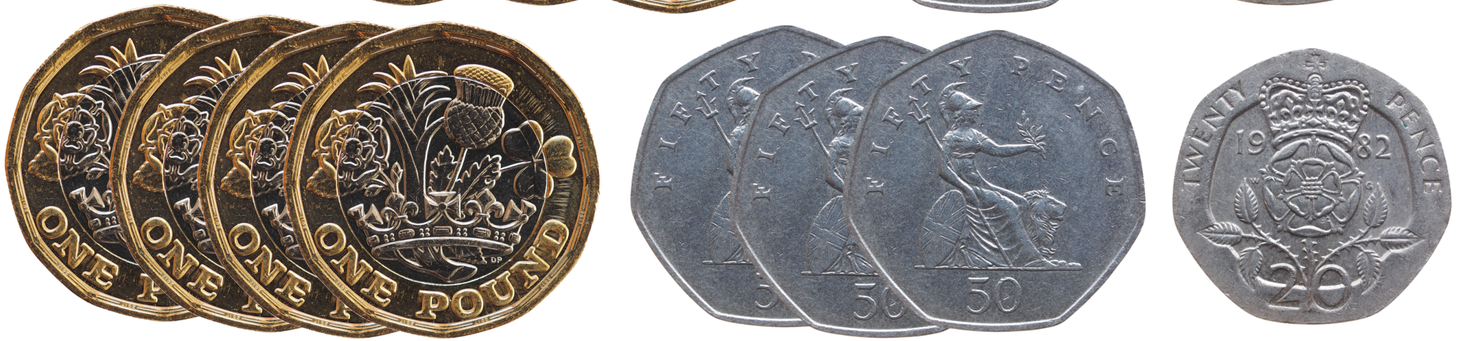

Stand with feet together

Correct Answer is:

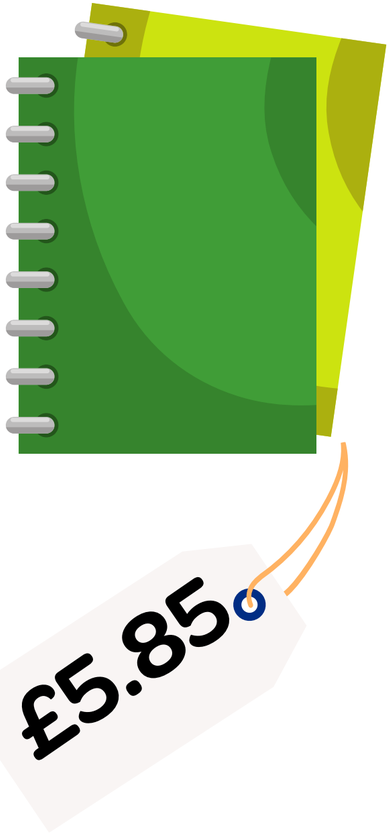

1.

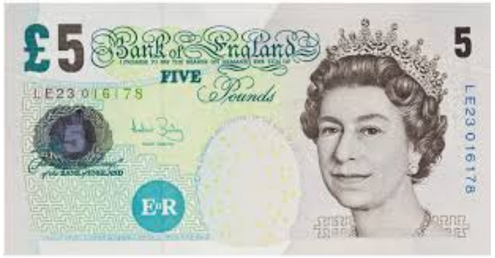

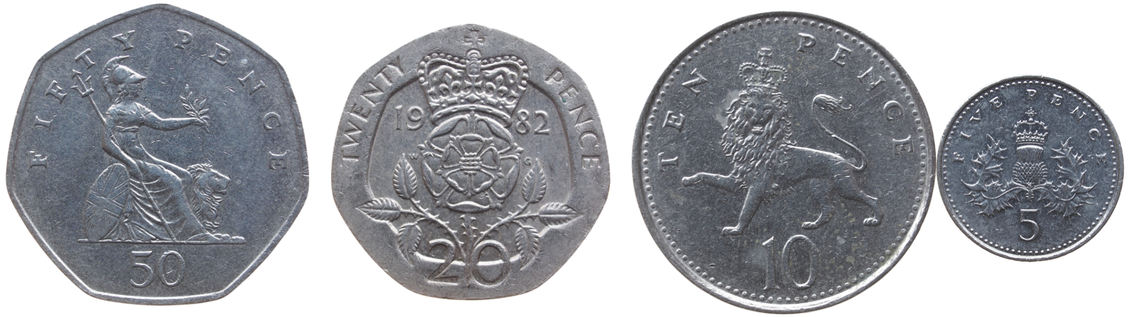

Balance on one leg

Chest Heart & Stroke

How much is it?

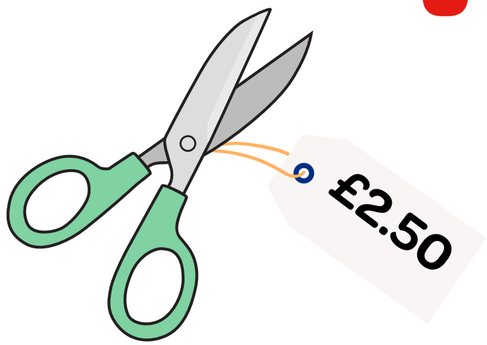

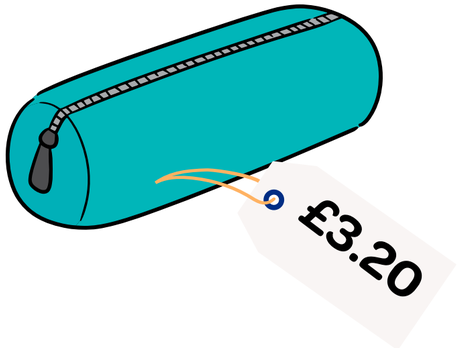

Add these items together for the answer

1.

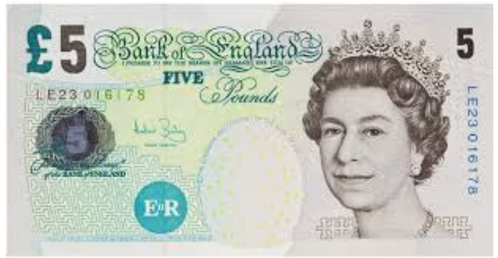

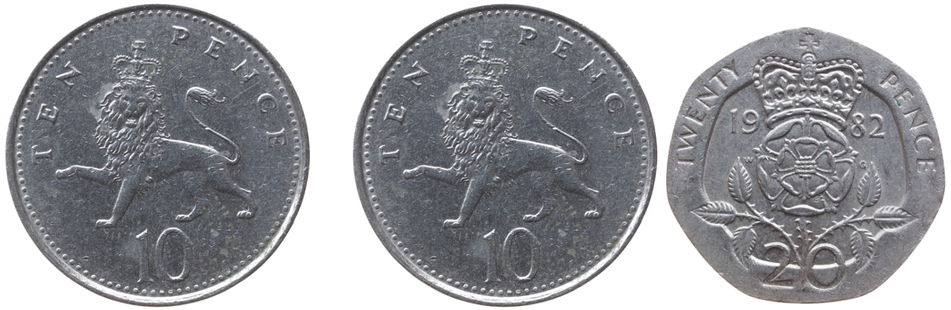

Balance on one leg

2.

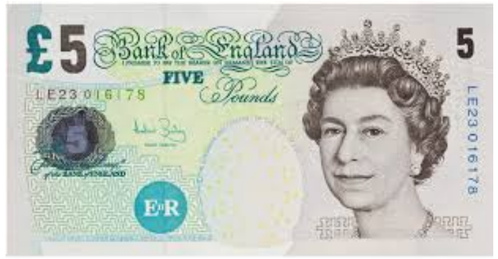

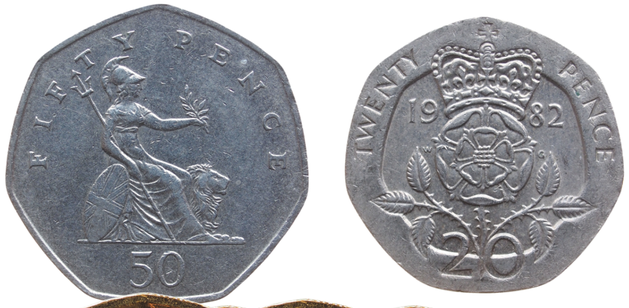

Stand with hands on head

3.

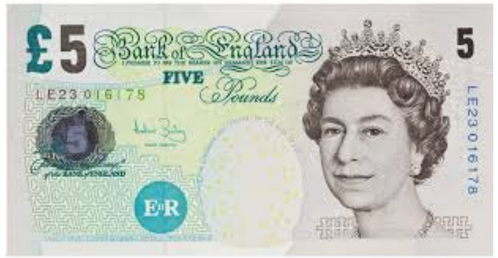

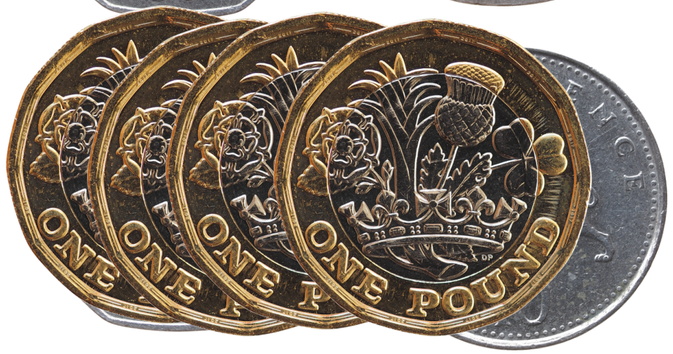

Stand with feet together

Correct Answer is:

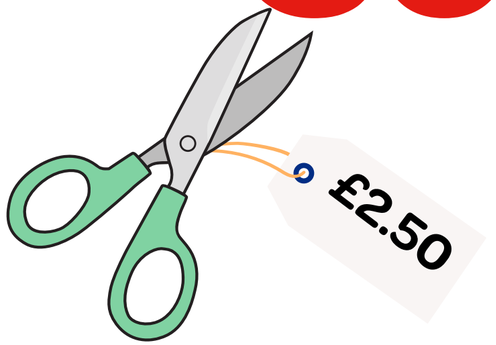

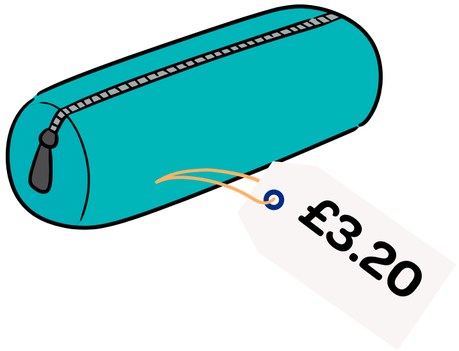

Add these items together for the answer

2.

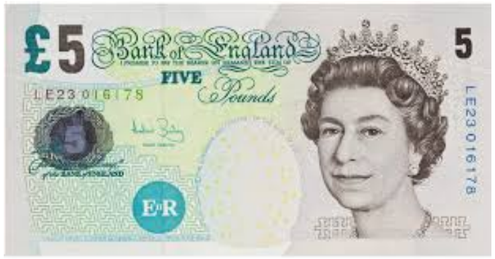

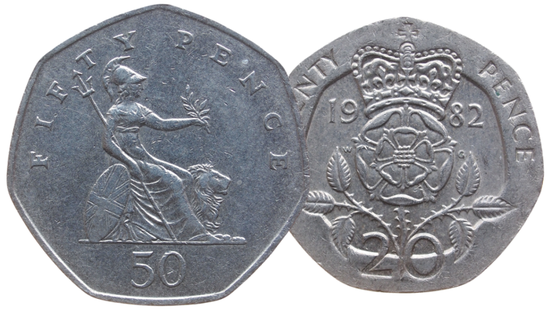

Stand with hands on head

How much is it?

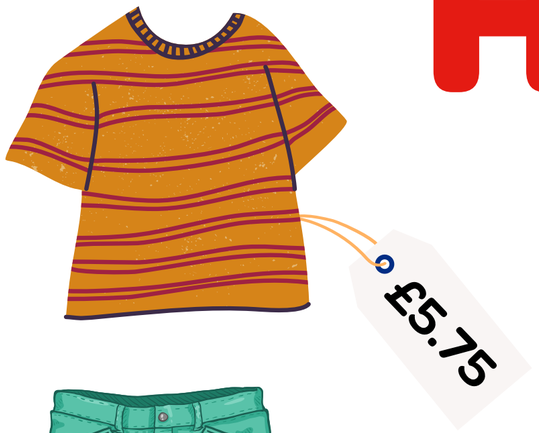

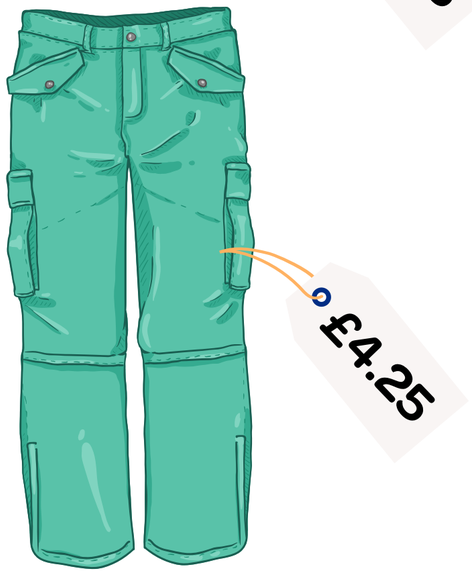

1. 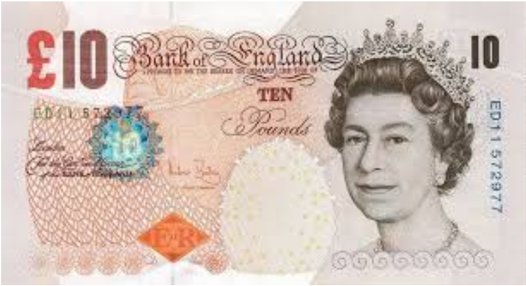

2. 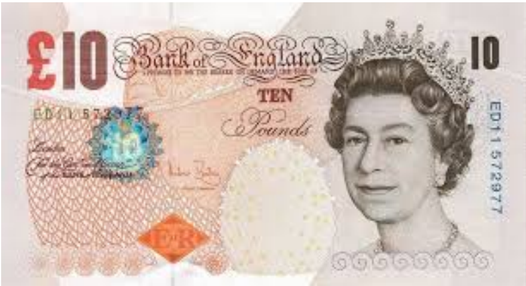

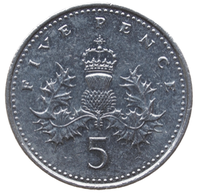

3. 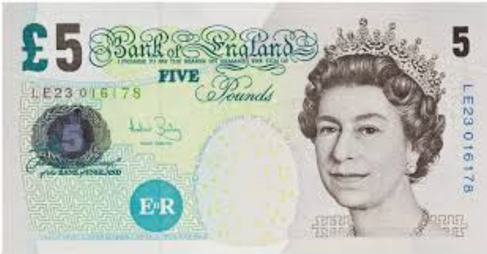

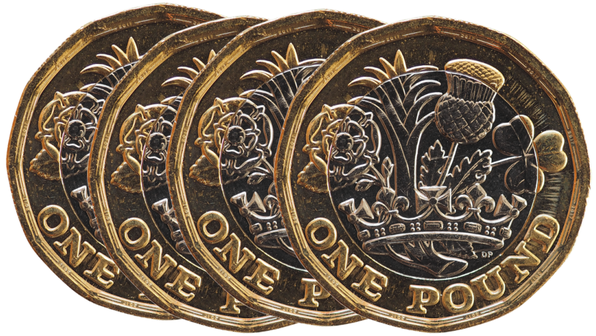

Balance on one leg

Stand with hands on head

Stand with feet together

Correct Answer is:

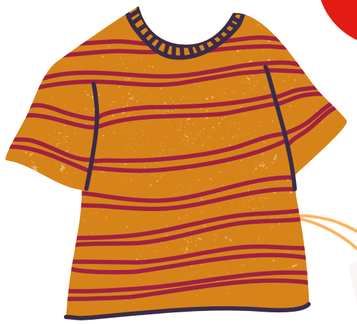

£5.75

1.

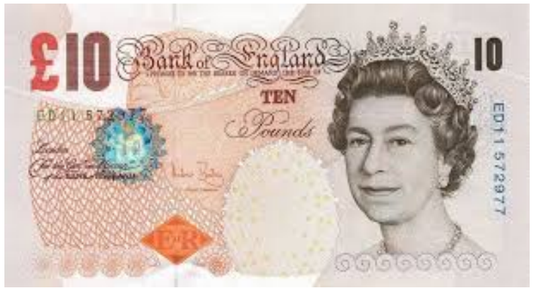

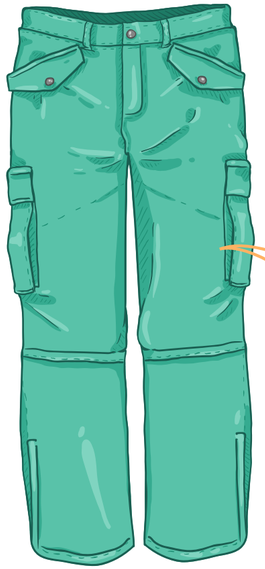

£4.25

Balance on one leg

How much is it?

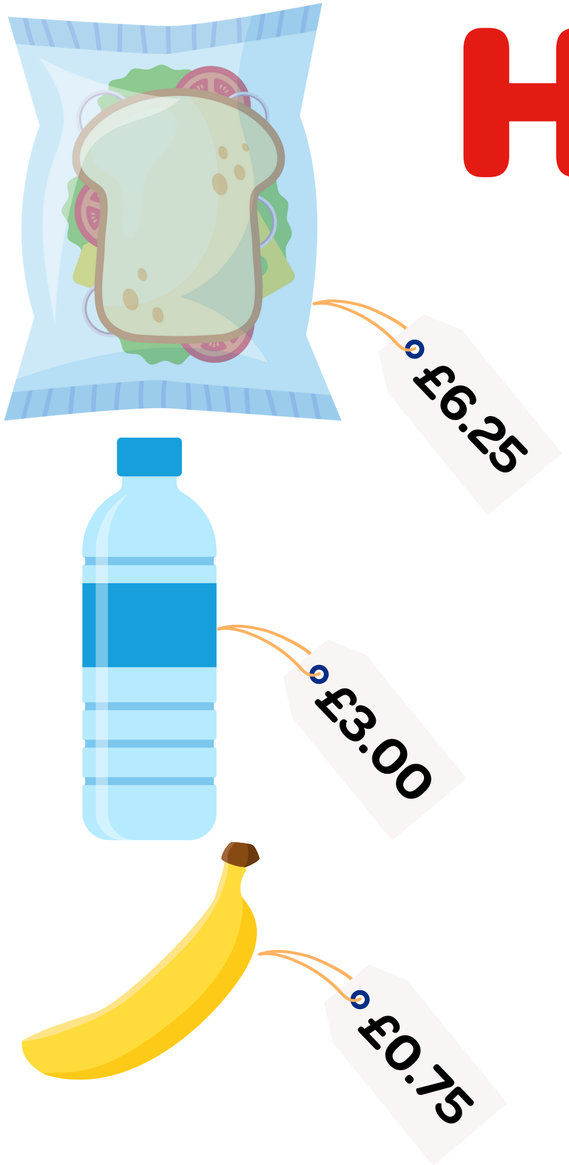

1.

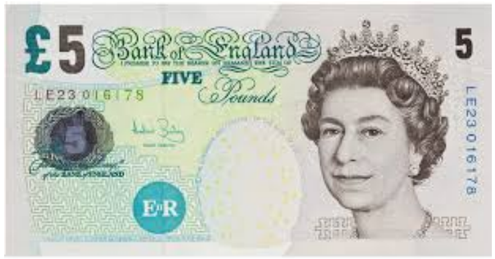

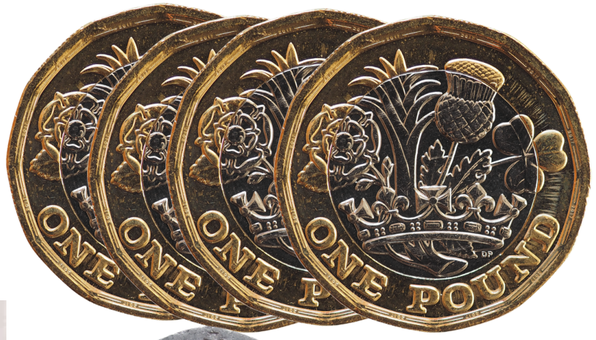

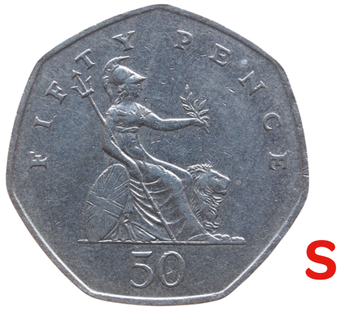

Balance on one leg

2.

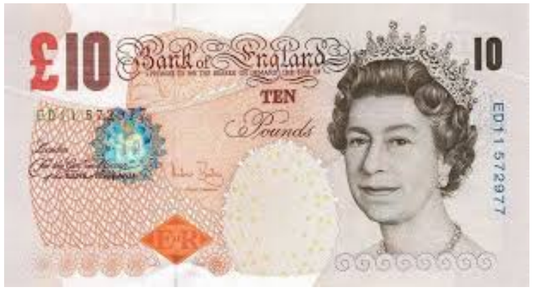

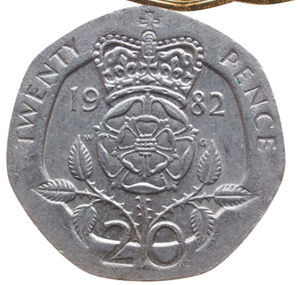

Stand with hands on head

3.

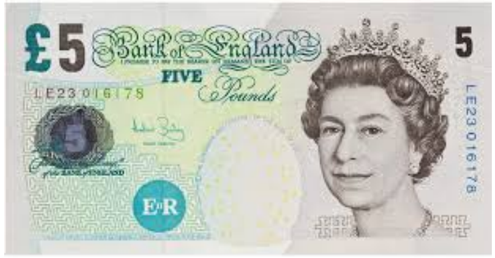

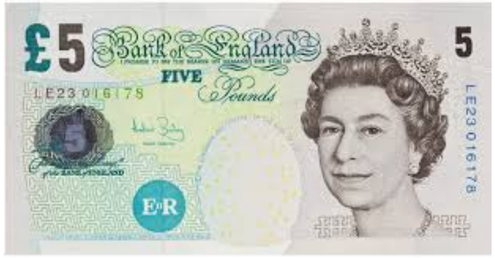

Stand with feet together

Correct Answer is:

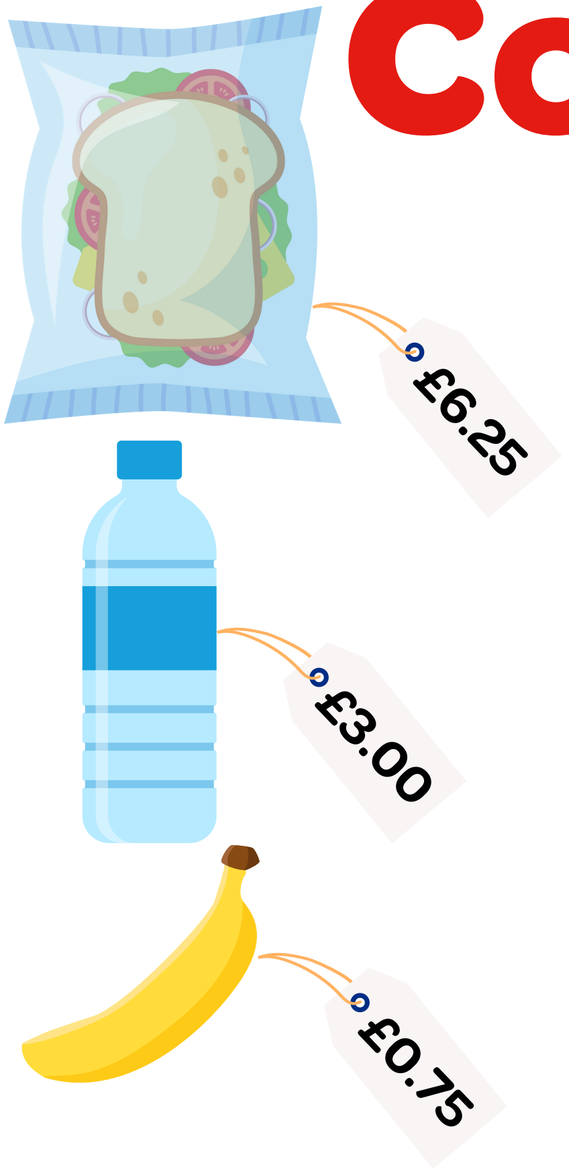

3.

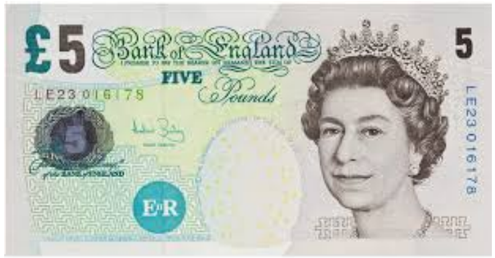

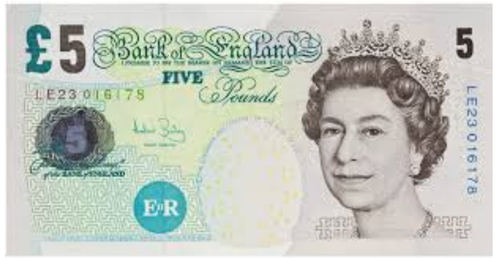

Stand with feet together